DIVIDE BY 5

KS1 – 2002 Paper

1.

29 Write the answer.

$45 \div 5 = \square$

KS1 – 2016 Paper - Arithmetic

2.

17

$35 \div 5 = \square$

KS1 – 2016 Paper - Arithmetic (Second)

3.

21

$55 \div 5 = \square$

1 mark

4.

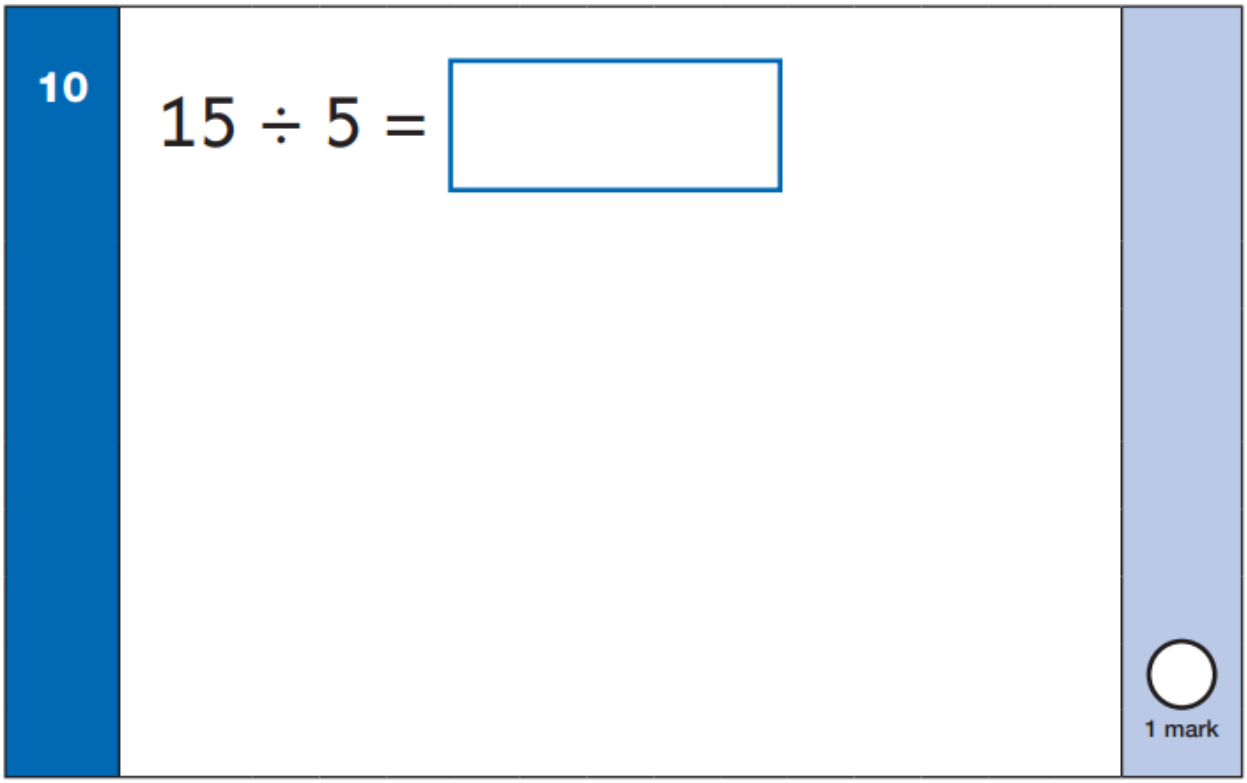

KS1 – 2022 Paper – Arithmetic

5.

22

$60 \div 5 = \boxed{}$

1 mark